Name _____

Order 3-Digit Numbers

Essential Question: How does place value help you order 3-digit numbers?

Model and Draw

You can order 249, 418, and 205 from least to greatest. First, compare the **hundreds**. Next, compare the tens and then the ones, if needed.

Hundreds	Tens	Ones
2	4	9
4	1	8
2	0	5

I compare the hundreds. 249 and 205 are both less than 418.

Which is less, 249 or 205? I compare the tens. 205 is less than 249, so 205 is the least.

205 < 249 < 418

least **greatest**

Share and Show

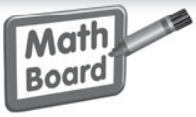

Write the numbers in order from least to greatest.

1.

672
515
532

____ < ____ < ____

2.

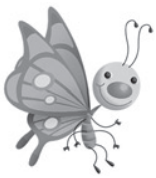

787
683
564

____ < ____ < ____

Math Talk Do you always need to compare the ones digits when you order numbers? Explain.

© Houghton Mifflin Harcourt Publishing Company

On Your Own

Write the numbers in order from least to greatest.

3.

359
715
608

____ < ____ < ____

4.

959
915
908

____ < ____ < ____

5.

343
341
348

____ < ____ < ____

6.

165
746
764

____ < ____ < ____

PROBLEM SOLVING REAL WORLD

7.

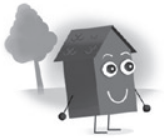

Brenda, Jean, and Pam play a video game. Brenda scores the highest. Jean scores the lowest.

Brenda	863
Jean	767
Pam	?

On the line, write a 3-digit number that could be Pam's score.

767 < ____ < 863

© Houghton Mifflin Harcourt Publishing Company

TAKE HOME ACTIVITY • Write three 3-digit numbers. Have your child tell you how to order the numbers from least to greatest.

Name _____

Checkpoint

Concepts and Skills

1. Write the missing sums in the addition table.

+	0	1	2	3	4	5	6	7	8	9	10
0	0	1	2	3	4	5		7		9	
1	1	2	3	4	5		7		9		11
2	2	3	4	5		7		9		11	12
3	3	4	5		7		9		11	12	13
4	4	5		7		9		11	12	13	14
5	5		7		9		11	12	13	14	15

Find the nearest ten.

2.

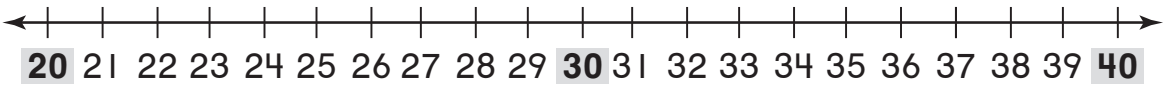

Estimate the sum of 24 and 36.

_____ + _____ = _____

An estimate of the sum is _____.

Find the nearest hundred.

3.

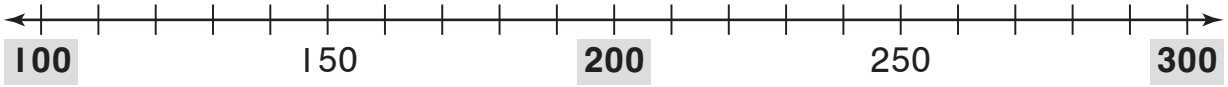

Estimate the sum of 285 and 122.

_____ + _____ = _____

An estimate of the sum is _____.

© Houghton Mifflin Harcourt Publishing Company

Find the nearest ten.

4.

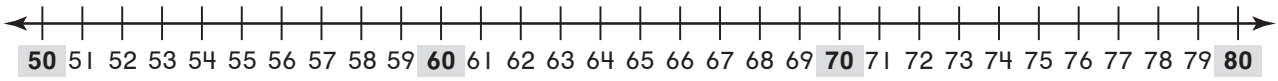

Estimate the difference of 72 − 59.

_____ − _____ = _____

An estimate of the difference is _____.

Find the nearest hundred.

5.

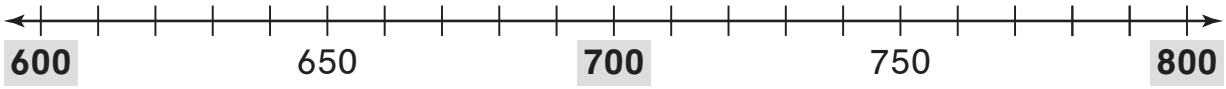

Estimate the difference of 792 and 619.

_____ − _____ = _____

An estimate of the difference is _____.

6. Which of the following numbers will make this true?

350 < 413 < _____.

- ○ 403
- ○ 398
- ○ 430
- ○ 331

© Houghton Mifflin Harcourt Publishing Company

Name _____

Equal Groups of 2

Essential Question: How can you find the total number in equal groups of 2?

Model and Draw

The pet store has 3 fishbowls in the window. There are 2 goldfish in each bowl. How many goldfish are there in all?

I can count the equal groups by twos—2, 4, 6—to find how many in all.

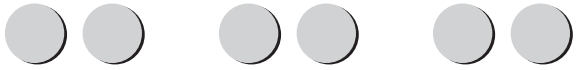

Make 3 groups of 2 counters.

3 groups of 2 is 6 in all.

Share and Show

Math Board

Complete the sentence to show how many in all.

1.

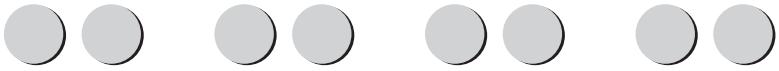

_____ groups of _____ is _____ in all.

2.

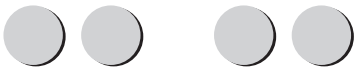

_____ groups of _____ is _____ in all.

3.

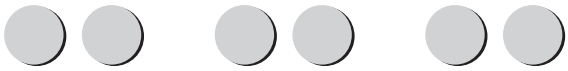

_____ groups of _____ is _____ in all.

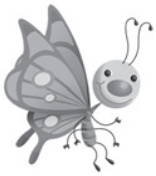

Math Talk How can you use counters to find 2 + 2 + 2 + 2 + 2?

© Houghton Mifflin Harcourt Publishing Company

On Your Own

Complete the sentence to show how many in all.

4. 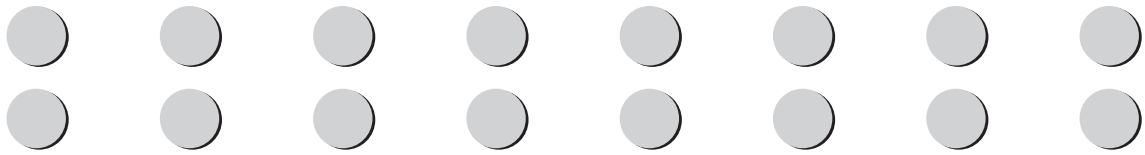

_____ groups of _____ is _____ in all.

5. 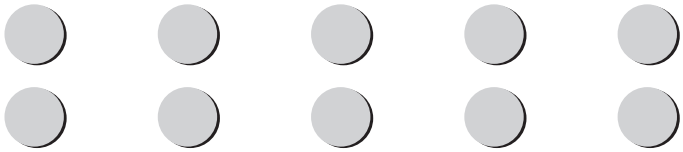

_____ groups of _____ is _____ in all.

6. 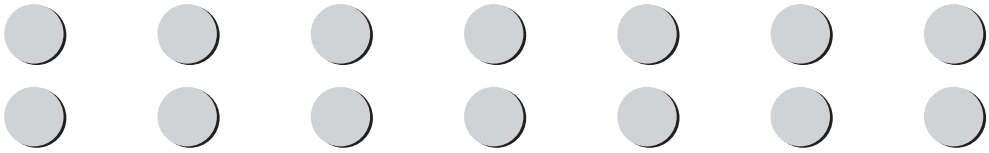

_____ groups of _____ is _____ in all.

7. 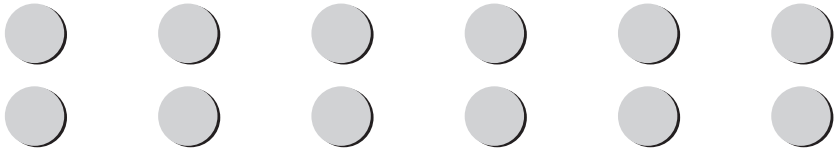

_____ groups of _____ is _____ in all.

PROBLEM SOLVING REAL WORLD

Solve. Write or draw to explain.

8.

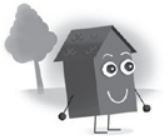

Coach Baker keeps 2 basketballs in each bin. There are 5 bins. How many basketballs are stored in the bins?

_____ basketballs

TAKE HOME ACTIVITY • Have your child draw groups of two Xs and tell you how to find how many there are in all.

© Houghton Mifflin Harcourt Publishing Company

Name _____

Equal Groups of 5

Essential Question: How can you find the total number in equal groups of 5?

Model and Draw

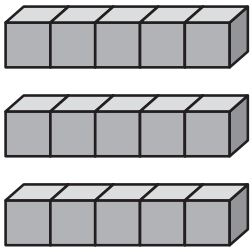

Luke made 3 cube trains. He connected 5 cubes in each train. How many cubes did he use in all?

Make 3 groups of 5 cubes.

I can count the equal groups by fives—5, 10, 15—to find how many in all.

3 groups of 5 is 15 in all.

Share and Show

Math Board

Complete the sentence to show how many in all.

1.

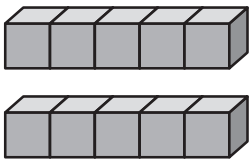

_____ groups of _____ is _____ in all.

2.

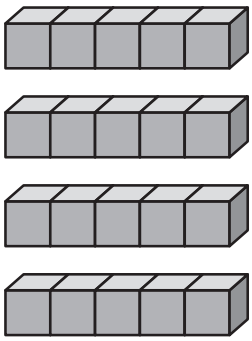

_____ groups of _____ is _____ in all.

3.

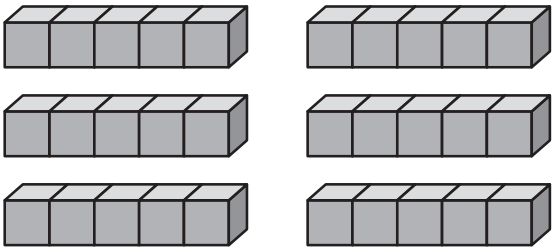

_____ groups of _____ is _____ in all.

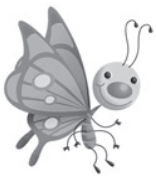

Math Talk How can you use addition to find how many in all in Exercise 2?

© Houghton Mifflin Harcourt Publishing Company

On Your Own

Complete the sentences to show how many in all.

4.

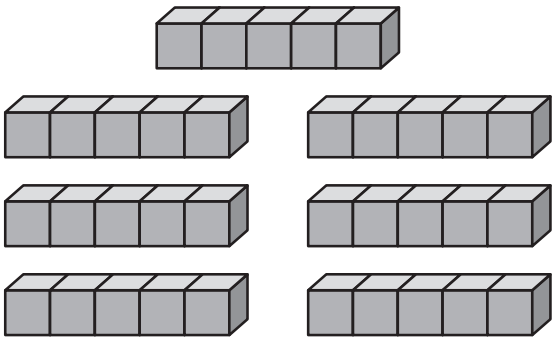

_____ groups of _____ is _____ in all.

5.

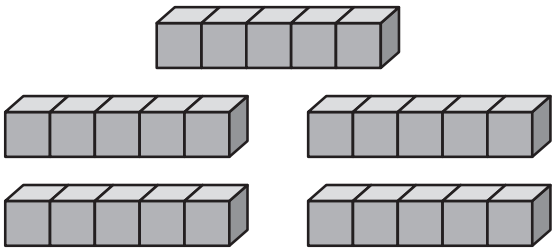

_____ groups of _____ is _____ in all.

6.

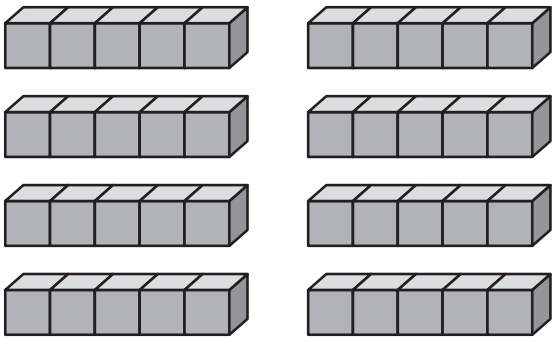

_____ groups of _____ is _____ in all.

PROBLEM SOLVING REAL WORLD

Solve. Write or draw to explain.

7.

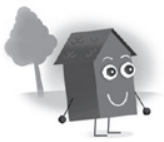

Gina fills 6 pages of her photo album. She puts 5 photos on each page. How many photos does Gina put in her album?

_____ photos

TAKE HOME ACTIVITY • Place your hands next to your child's hands. Ask how many groups of 5 fingers. Have your child tell you how to find how many in all. How many fingers in all?

© Houghton Mifflin Harcourt Publishing Company

Name _____

Equal Groups of 10

Essential Question: How can you find the total number in equal groups of 10?

Model and Draw

There are 4 packs of juice. Each pack has 10 juice boxes. How many juice boxes are there in all?

I can count the equal groups by tens—10, 20, 30, 40—to find how many in all.

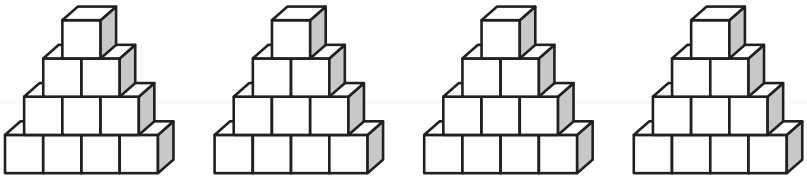

Make 4 groups of 10 cubes.

4 groups of 10 is 40 in all.

Share and Show

Math Board

Complete the sentence to show how many in all.

1.

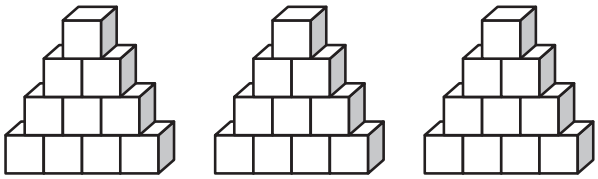

_____ groups of _____ is _____ in all.

2.

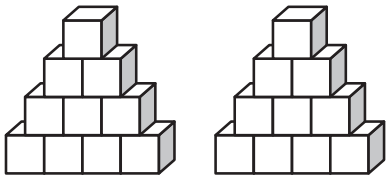

_____ groups of _____ is _____ in all.

3.

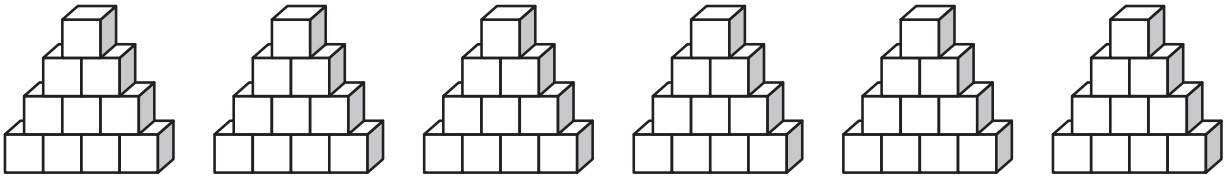

_____ groups of _____ is _____ in all.

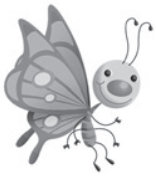

Math Talk How many groups of ten are in 70? Explain.

© Houghton Mifflin Harcourt Publishing Company

On Your Own

Complete the sentence to show how many in all.

4.

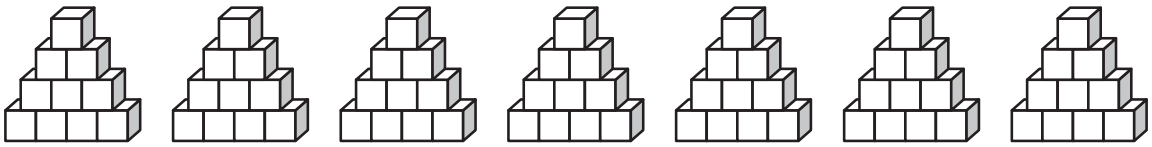

_____ groups of _____ is _____ in all.

5.

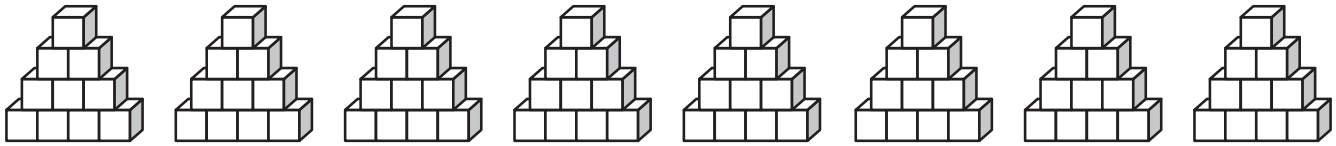

_____ groups of _____ is _____ in all.

6.

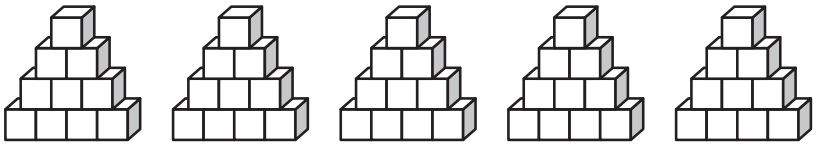

_____ groups of _____ is _____ in all.

PROBLEM SOLVING REAL WORLD

Solve. Write or draw to explain.

7.

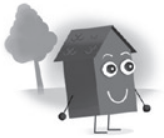

To count his pennies, Travis puts 10 pennies in a stack. He makes 4 stacks. How many pennies does Travis have?

_____ pennies

TAKE HOME ACTIVITY • Give your child 30 pieces of macaroni or other small objects. Have your child make groups of 10. Ask how many groups there are. Ask your child to tell you how to find how many in all. How many pieces in all?

© Houghton Mifflin Harcourt Publishing Company