Name _____

Find Sums on an Addition Table

Essential Question How do you find sums on an addition table?

Model and Draw

3 + 4 = ?

The sum for 3 + 4 is found where row 3 and column 4 meet.

3 + 4 = 7

column

row

+	0	1	2	3	4
0	0	1	2	3	4
1	1	2	3	4	5
2	2	3	4	5	6
3	3	4	5	6	7
4	4	5	6	7	8

Share and Show

Math Board

1.

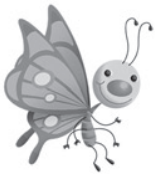

Write the missing sums in the addition table.

+	0	1	2	3	4	5	6	7	8	9	10
0	0	1	2	3	4	5	6			9	
1	1	2	3	4	5	6			9		11
2	2	3	4	5	6			9		11	12
3	3	4	5	6			9		11	12	13
4	4	5	6			9		11	12	13	14
5	5	6			9		11	12	13	14	15
6	6			9		11	12	13	14	15	16
7			9		11	12	13	14	15	16	17
8		9		11	12	13	14	15	16	17	18
9	9		11	12	13	14	15	16	17	18	19
10		11	12	13	14	15	16	17	18	19	20

Math Talk Describe a pattern in the addition table.

© Houghton Mifflin Harcourt Publishing Company

On Your Own

2. Write the missing sums in the addition table.

+	0	1	2	3	4	5	6	7	8	9	10
0	0	1	2	3	4	5	6	7	8	9	10
1	1	2	3	4	5	6	7	8	9	10	
2	2	3	4	5	6	7	8	9	10		12
3	3	4	5	6	7	8	9	10		12	
4	4	5	6	7	8	9	10		12		
5	5	6	7	8	9	10		12			15
6	6	7	8	9	10		12			15	16
7	7	8	9	10		12			15	16	17
8	8	9	10		12			15	16	17	18
9	9	10		12			15	16	17	18	19
10	10		12			15	16	17	18	19	20

PROBLEM SOLVING REAL WORLD

Solve. Write or draw to explain.

3.

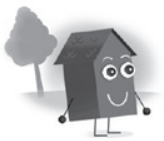

Natasha has 13 apples. Some apples are red and some are green. She has more red apples than green apples. How many red apples and how many green apples could she have?

TAKE HOME ACTIVITY • Ask your child to explain how to use the addition table to find the sum of 8 + 6.

© Houghton Mifflin Harcourt Publishing Company

Name _____

Estimate Sums: 2-Digit Addition

Essential Question How can you estimate the sum of two 2-digit numbers?

Model and Draw

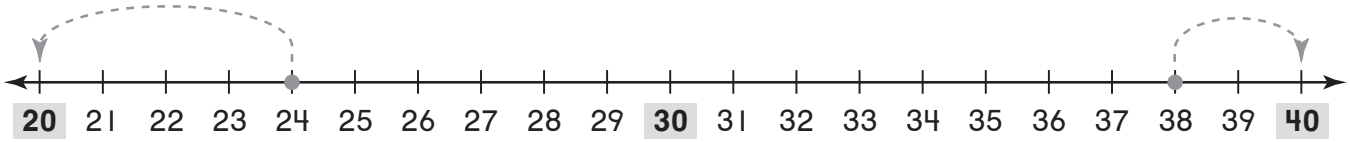

Estimate the sum of 24 + 38.

Find the nearest ten for each number.

20 + 40 = 60

An estimate of the sum is 60.

Share and Show

Math Board

Find the nearest ten for each number.

1.

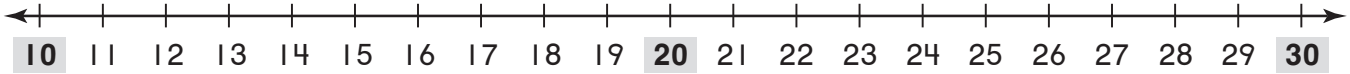

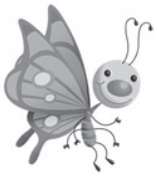

Estimate the sum of 18 + 29.

Add the tens to estimate.

_____ + _____ = _____

An estimate of the sum is _____.

Math Talk How did you know which ten is nearest to 18?

© Houghton Mifflin Harcourt Publishing Company

On Your Own

Find the nearest ten for each number.
Add the tens to estimate.

2.

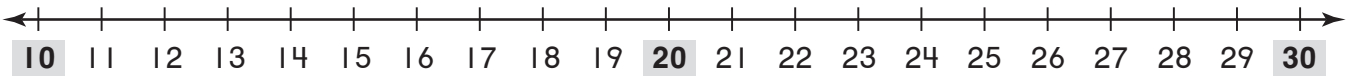

Estimate the sum of 13 + 28.

_____ + _____ = _____

An estimate of the sum is _____.

3.

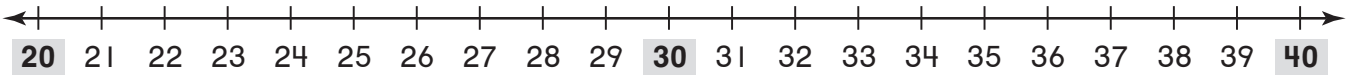

Estimate the sum of 31 + 22.

_____ + _____ = _____

An estimate of the sum is _____.

PROBLEM SOLVING REAL WORLD

Solve. Write or draw to explain.

4.

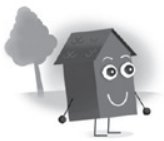

Mark has 34 pennies. Emma has 47 pennies. About how many pennies do they have altogether?

about _____ pennies

TAKE HOME ACTIVITY • **Ask your child to use the number line for Exercise 2 and describe how to estimate the sum of 27 + 21.**

© Houghton Mifflin Harcourt Publishing Company

Name _____

Estimate Sums: 3-Digit Addition

Essential Question How can you estimate the sum of two 3-digit numbers?

Model and Draw

Estimate the sum of 189 + 284.

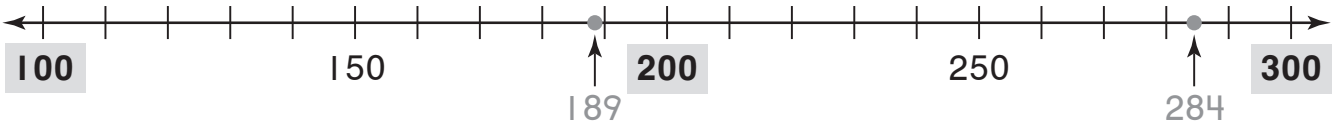

Find the nearest hundred for each number.

200 + 300 = 500

An estimate of the sum is 500.

Share and Show

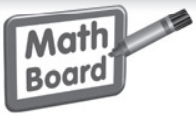

Find the nearest hundred for each number.
Add the hundreds to estimate.

1.

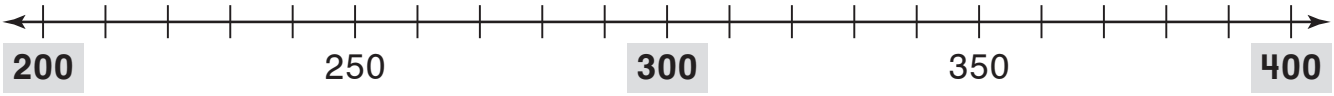

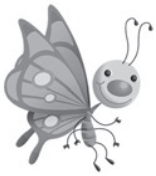

Estimate the sum of 229 + 386.

_____ + _____ = _____

An estimate of the sum is _____.

Math Talk How do you know which two hundreds a 3-digit number is between?

© Houghton Mifflin Harcourt Publishing Company

On Your Own

Find the nearest hundred for each number.
Add the hundreds to estimate.

2.

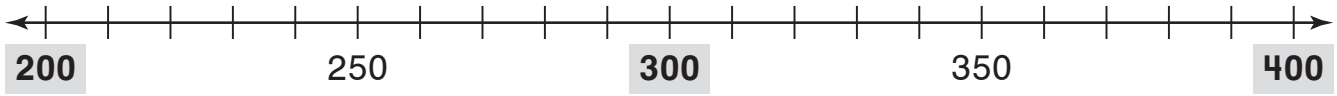

Estimate the sum of 324 + 218.

_____ + _____ = _____

An estimate of the sum is _____.

3.

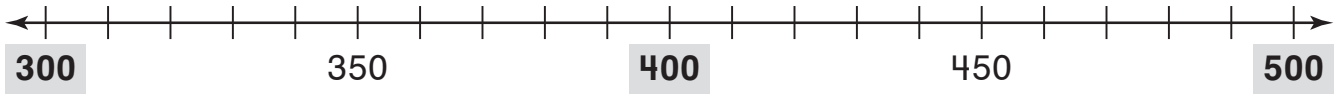

Estimate the sum of 468 + 439.

_____ + _____ = _____

An estimate of the sum is _____.

PROBLEM SOLVING REAL WORLD

Solve. Write or draw to explain.

4.

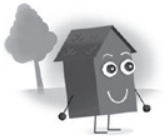

There are 375 yellow fish and 283 blue fish swimming around a coral reef. About how many fish are there altogether?

about _____ fish

TAKE HOME ACTIVITY • Ask your child to use the number line for Exercise 2 and describe how to estimate the sum of 215 + 398.

© Houghton Mifflin Harcourt Publishing Company

Name _____

Estimate Differences: 2-Digit Subtraction

Essential Question How can you estimate the difference of two 2-digit numbers?

Model and Draw

Estimate the difference of 62 − 48.

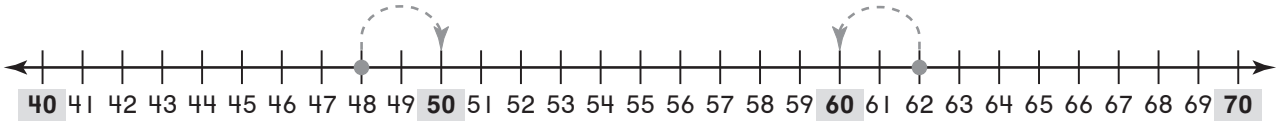

Find the nearest ten for each number.

60 − 50 = 10

An estimate of the difference is 10

Share and Show

Math Board

Find the nearest ten for each number.
Subtract the tens to estimate.

1.

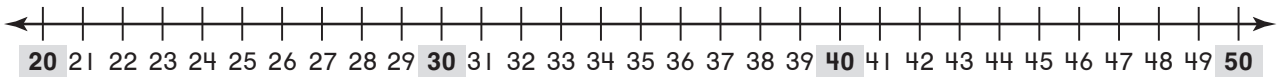

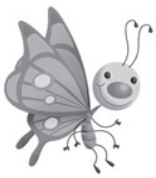

Estimate the difference of 42 − 29.

_____ − _____ = _____

An estimate of the difference is _____.

Math Talk How do you know which two tens a number is between?

© Houghton Mifflin Harcourt Publishing Company

On Your Own

Find the nearest ten for each number.
Subtract the tens to estimate.

2.

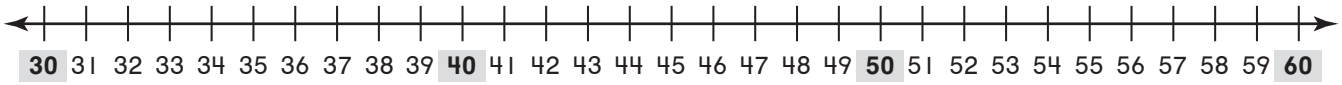

Estimate the difference of 51 − 39.

_____ − _____ = _____

An estimate of the difference is _____.

3.

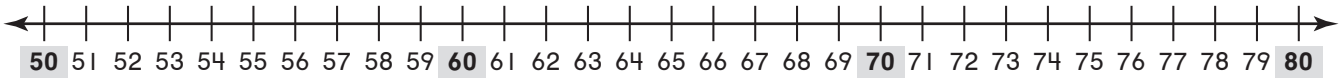

Estimate the difference of 79 − 56.

_____ − _____ = _____

An estimate of the difference is _____.

PROBLEM SOLVING REAL WORLD

Solve. Write or draw to explain.

4.

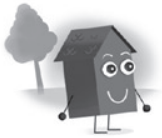

A farmer has 91 cows. 58 of the cows are in the barn. About how many of the cows are not in the barn?

about _____ cows

TAKE HOME ACTIVITY • Ask your child to use the number line for Exercise 2 and describe how to estimate the difference of 57 − 41.

© Houghton Mifflin Harcourt Publishing Company

Name _____

Estimate Differences: 3-Digit Subtraction

Essential Question How can you estimate the difference of two 3-digit numbers?

Model and Draw

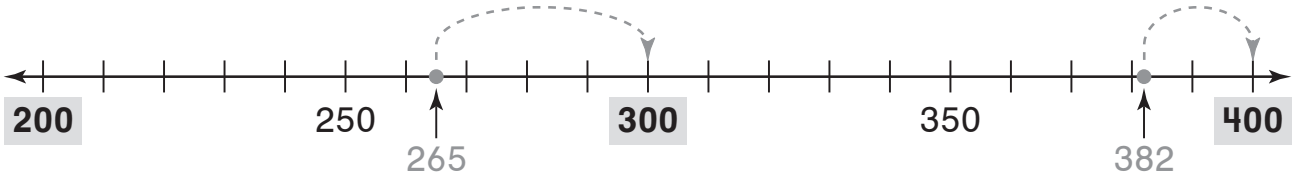

Estimate the difference of 382 − 265.
Find the nearest hundred for each number.

400 _ 300 _ = 100

An estimate of the difference is 100.

Share and Show

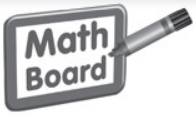

Find the nearest hundred for each number.
Subtract the hundreds to estimate.

1.

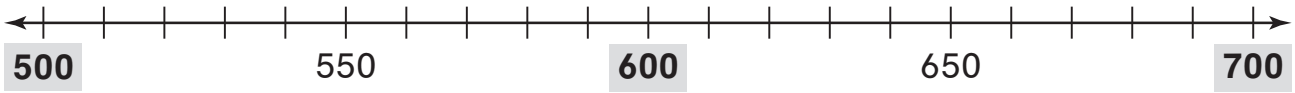

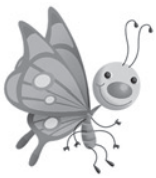

Estimate the difference of 674 − 590.

_____ − _____ = _____

An estimate of the difference is _____.

Math Talk How did you know which hundred is nearest to 674?

© Houghton Mifflin Harcourt Publishing Company

On Your Own

Find the nearest hundred for each number.
Subtract the hundreds to estimate.

2.

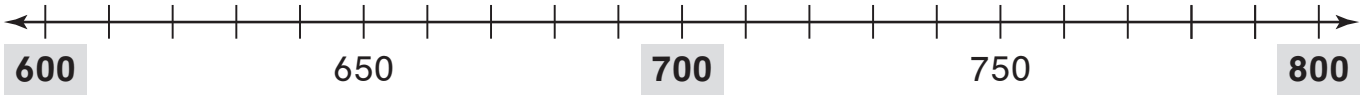

Estimate the difference of 791 − 612.

_____ − _____ = _____

An estimate of the difference is _____.

3.

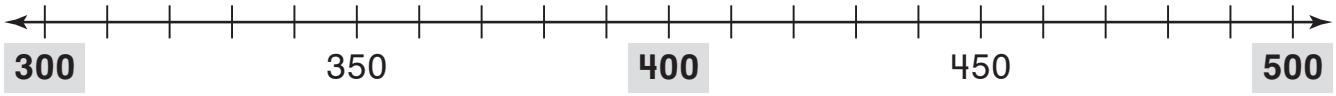

Estimate the difference of 487 − 309.

_____ − _____ = _____

An estimate of the difference is _____.

PROBLEM SOLVING REAL WORLD

Solve. Write or draw to explain.

4.

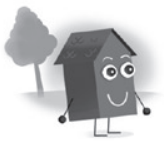

A mail carrier had 819 letters to deliver. Then she delivered 687 letters. About how many letters does she still have to deliver?

about _____ letters

TAKE HOME ACTIVITY • Ask your child to use the number line for Exercise 2 and describe how to estimate the difference of 786 − 611.

© Houghton Mifflin Harcourt Publishing Company