Chapter 10

School-Home Letter

Dear Family,

My class started Chapter 10 this week. In this chapter, I will show data with tally charts and graphs. I will also ask and answer questions about the charts and graphs.

Love, _____

Vocabulary

bar graph a graph that uses bars to show information

picture graph a graph that uses pictures to show information

tally chart a chart that uses tally marks to record information

tally mark a line that stands for one person or thing

Home Activity

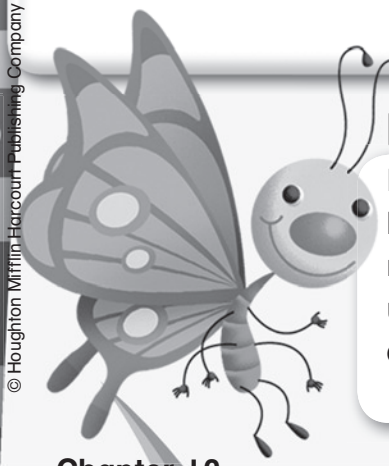

Help your child keep track of the weather on a calendar for a week or longer. Then help your child use the data to make a picture graph. Use the graph to compare the number of days that were sunny, cloudy, and rainy.

Weather This Week								
sunny	○	○	○	○				
cloudy	○	○	○					
raniy	○							

Each ○ stands for 1 day.

Literature

Look for these books in a library. These books will reinforce your child's understanding of data and graphs.

The Great Graph Contest
by Loreen Leedy. Holiday House, 2006.

Graphing Favorite Things
by Jennifer Marrewa. Weekly Reader® Books, 2008.

© Houghton Mifflin Harcourt Publishing Company

Capítulo 10

Carta para la casa

Querida familia:

Mi clase comenzó el Capítulo 10 esta semana. En este capítulo, mostraré datos con tablas de conteo y gráficas. También haré y responderé preguntas sobre tablas y gráficas.

Con cariño, _____

Vocabulario

gráfica de barras una gráfica que utiliza barras para mostrar información

pictografía una gráfica que utiliza dibujos para mostrar información

tabla de conteo una tabla que utiliza marcas para registrar información

marca de conteo una línea que representa una persona o una cosa

Actividad para la casa

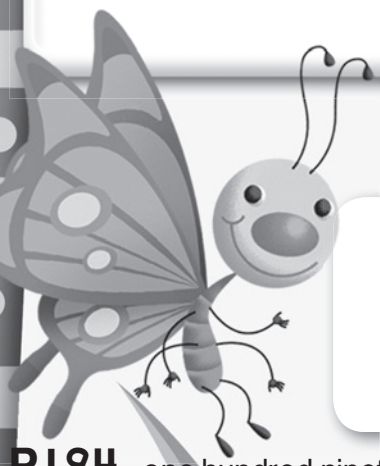

Ayude a su hijo para que siga el clima usando un calendario durante una semana o más. Luego ayude a su hijo para que use los datos para hacer una pictografía. Usen la gráfica para comparar el número de días soleados, nublados y lluviosos.

Weather This Week								
sunny	○	○	○	○				
cloudy	○	○	○					
rainy	○							

Cada ○ representa 1 diá.

Literatura

Busque estos libros en una biblioteca. Estos libros reforzarán el aprendizaje de su hijo sobre datos y gráficas.

The Great Graph Contest por Loreen Leedy. Holiday House, 2006.

Graphing Favorite Things por Jennifer Marrewa. Weekly Reader® Books, 2008.

Albert Whitman and Company, 1993.

© Houghton Mifflin Harcourt Publishing Company

Name _____

Read Picture Graphs

Our Favorite Outdoor Activity								
biking								
skating								
running								

Each stands for 1 child.

Use the picture graph to answer the question.

1.

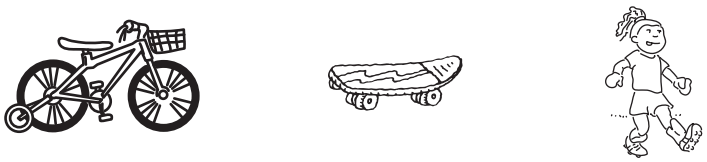

How many children chose ?

_____ children

2. How many children chose and altogether?

_____ children

3. Which activity did the most children choose? Circle.

PROBLEM SOLVING REAL WORLD

Write a number sentence to solve the problem.
Use the picture graph at the top of the page.

4. How many more children chose than ?

_____ more children

_____ ◯ _____ ◯ _____

© Houghton Mifflin Harcourt Publishing Company

Lesson Check

Use the picture graph to answer the question.

Do you do chores at home?								
yes	☺	☺	☺	☺	☺	☺	☺	☺
no	☺	☺	☺	☺	☺	☺		

Each ☺ stands for 1 child.

1. How many children do chores at home?

2 children ○ 6 children ○ 8 children ○ 14 children ○

2. How many more children answered yes than no?

2 more ○ 6 more ○ 8 more ○ 16 more ○

Spiral Review

3. What number is ten less than 82? (Lesson 7.5)

92 ○ 83 ○ 81 ○ 72 ○

4. Count forward. What number is missing? (Lesson 6.1)

110, 111, 112, _____, 114

100 ○ 113 ○ 114 ○ 115 ○

© Houghton Mifflin Harcourt Publishing Company

Name _____

Make Picture Graphs

Which dinosaur do the most children like best? Ask 10 friends. Draw 1 circle for each child's answer.

Our Favorite Dinosaur										
Tyrannosaurus										
Triceratops										
Apatosaurus										

Each ○ stands for 1 child.

Use the picture graph to answer the question.

1. How many children chose ? _____ children

2. How many children chose and altogether? _____ children

3. Which dinosaur did the fewest children choose? Circle.

4. Which dinosaur did the most children choose? Circle.

PROBLEM SOLVING REAL WORLD

5. Write your own question about the graph.

_____

_____

_____

_____

_____

© Houghton Mifflin Harcourt Publishing Company

Lesson Check

Use the picture graph to answer the question.

Which Hand Do You Use to Eat?								
left	○	○	○					
right	○	○	○	○	○	○	○	○

Each ○ stands for 1 child.

1. How many children use their right hand?

3 ○ 6 ○ 8 ○ 11 ○

2. How many more children use their right hand than their left?

3 more ○ 5 more ○ 6 more ○ 8 more ○

Spiral Review

3. What is the sum? **(Lesson 8.1)**

$6 + 3 =$ _____

3 ○ 6 ○ 8 ○ 9 ○

4. What is the difference of $60 - 20$? **(Lesson 8.3)**

8 ○ 40 ○ 62 ○ 80 ○

© Houghton Mifflin Harcourt Publishing Company

Name _____

Read Bar Graphs

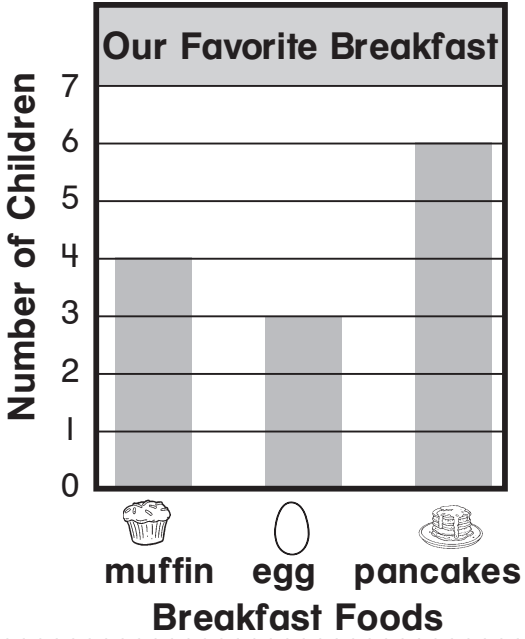

Use the bar graph to answer the question.

1. How many children chose ◯?

_____ children

2. How many children chose 🧁?

_____ children

3. How many children chose 🧁 or ◯?

_____ children

4. How many more children chose 🥞 than ◯?

_____ more children

PROBLEM SOLVING REAL WORLD

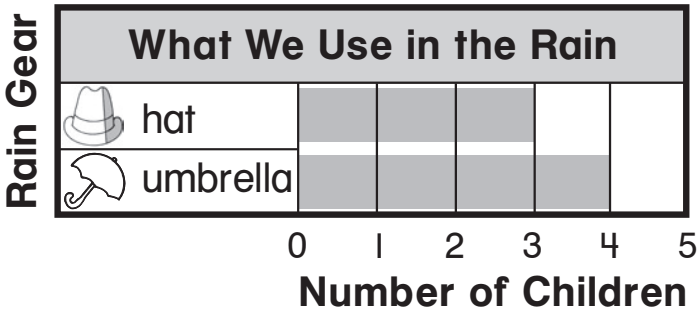

Use the bar graph to answer the question.

5. Claudette uses an ☂. Add her to the graph. Now how many more children use an ☂ than a 🎩?

_____ more children

© Houghton Mifflin Harcourt Publishing Company

Lesson Check

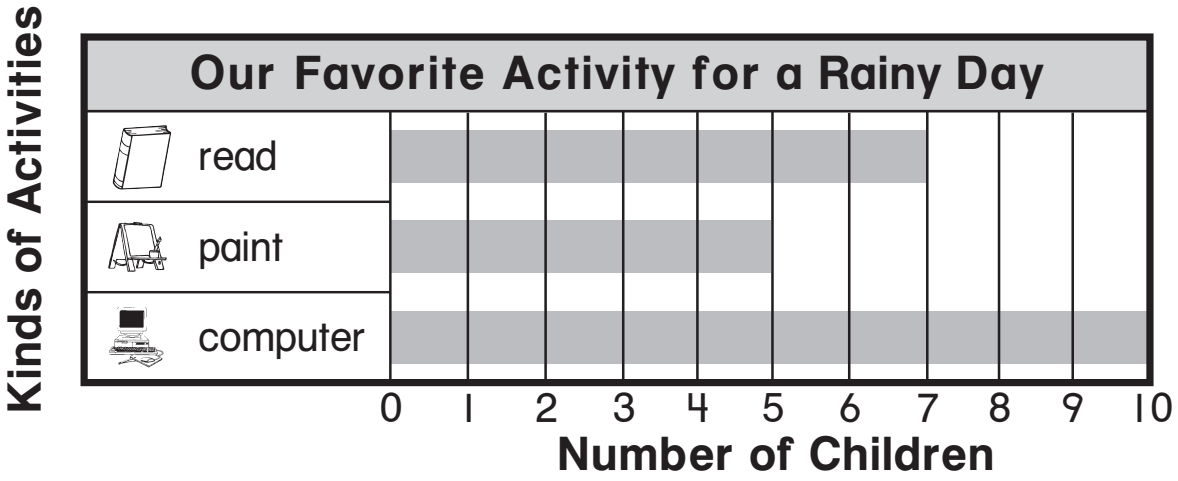

Use the bar graph to answer the question.

1. How many more children chose 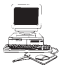 than 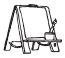 ?

2	3	5	15
○	○	○	○

Spiral Review

2. Which subtraction sentence can you solve by using $9 + 7 = 16$? (Lesson 4.3)

○ $9 - 7 =$ ___
○ $9 - 6 =$ ___
○ $10 - 7 =$ ___
○ $16 - 7 =$ ___

3. How many fewer 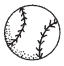 are there ? (Lesson 2.5)

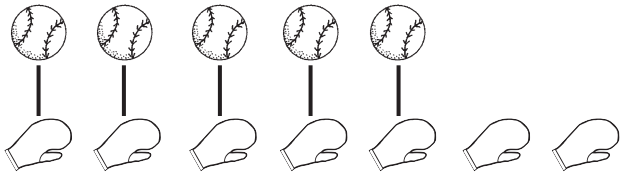

$7 - 5 =$ ___

1 fewer 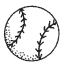	2 fewer 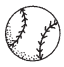	3 fewer 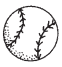	12 fewer 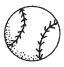
○	○	○	○

© Houghton Mifflin Harcourt Publishing Company

Name _____

Make Bar Graphs

Which is your favorite meal?

1.

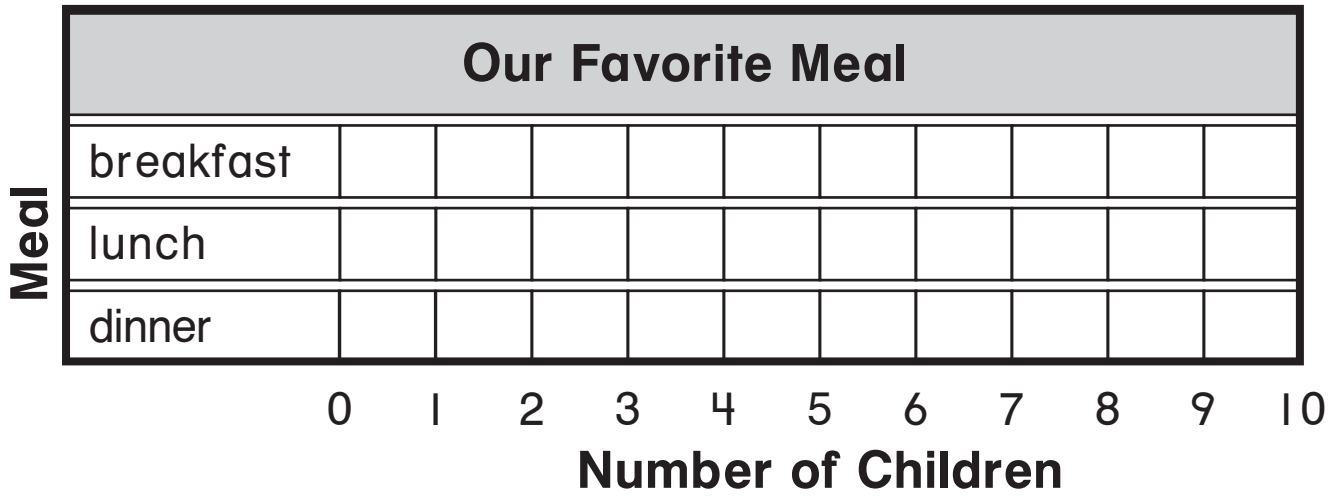

Ask 10 friends which meal they like best.
   Make a bar graph.

2. How many children chose breakfast?

   _____ children

3. Which meal was chosen by the most children?

   _____

PROBLEM SOLVING REAL WORLD

4. What if 10 children chose breakfast?
   How many children could choose lunch or dinner?

   _____ children

© Houghton Mifflin Harcourt Publishing Company

Lesson Check

Use the bar graph to answer the question.

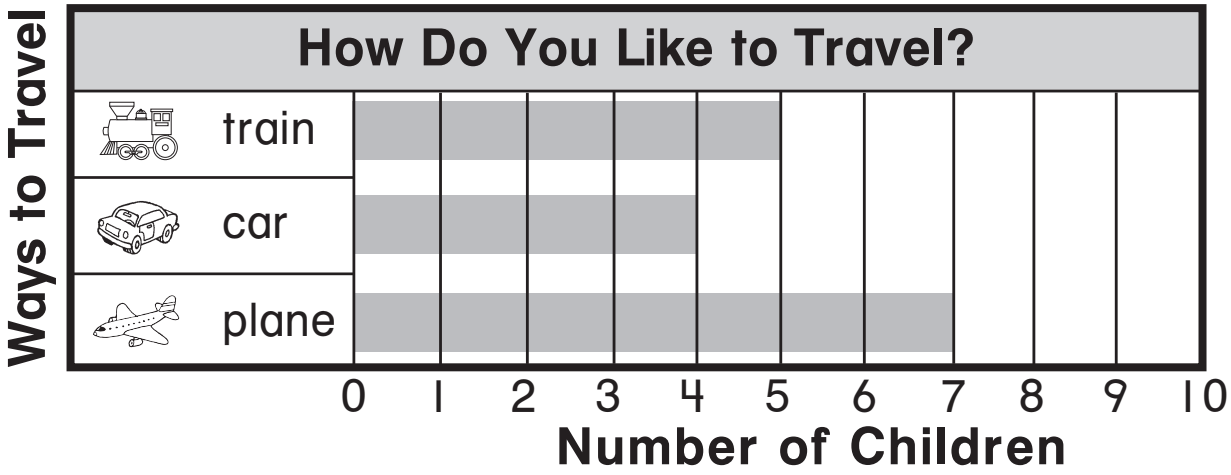

1. How many more children chose 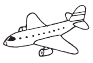 than 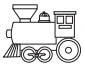 ?

2	5	7	12
○	○	○	○

Spiral Review

2. Which completes the related facts? (Lesson 5.2)

$7 + 8 = 15$ $\quad$ $15 - 8 = 7$

$8 + 7 = 15$ $\quad$ $\square$

○ $8 - 7 = 1$ $\quad$ ○ $15 - 7 = 8$

○ $7 + 7 = 14$ $\quad$ ○ $8 + 8 = 16$

3. What is the sum? (Lesson 8.7)

$$\begin{array}{r} 43 \\ +\ 21 \\ \hline \end{array}$$

21	24	62	64
○	○	○	○

© Houghton Mifflin Harcourt Publishing Company

Name _____

Read Tally Charts

Complete the tally chart.

Our Favorite Vegetable		Total
beans	IIII	
corn	~~IIII~~ III	
carrots	~~IIII~~	

Use the tally chart to answer each question.

1. How many children chose ? _____ children

2. How many children chose ? _____ children

3. How many more children chose than ? _____ more children

4. Which vegetable did the most children choose? Circle.

PROBLEM SOLVING REAL WORLD

Complete each sentence about the tally chart.
Write **greater than**, **less than**, or **equal to**.

5. The number of children who chose is _____ the number who chose .

6. The number of children who chose is _____ the number who chose .

© Houghton Mifflin Harcourt Publishing Company

Lesson Check

Use the tally chart to answer each question.

Our Favorite Pet	
dog	𝍸 II
cat	𝍸
fish	II

1. How many children chose ?

○ 4
○ 5
○ 7
○ 8

2. How many more children chose than ?

4 more	5 more	6 more	7 more
○	○	○	○

Spiral Review

3. There are 8 apples.
6 apples are red.
The rest are green.
How many apples are green? (Lesson 2.4)

7	5	2	0
○	○	○	○

4. What is the sum? (Lesson 8.5)

$$34 + 40 = \_\_\_\_$$

64	70	73	74
○	○	○	○

© Houghton Mifflin Harcourt Publishing Company

Name _____

Make Tally Charts

Which color do most children like best? Ask 10 friends. Make 1 tally mark for each child's answer.

Favorite Color		Total
red		
blue		

1. How many children chose red?

   ____ children

2. How many children chose blue?

   ____ children

3. Circle the color that was chosen by fewer children.

   red blue

PROBLEM SOLVING REAL WORLD

Jason asked 10 friends to choose their favorite game. He will ask 10 more children.

Our Favorite Game	
tag	I
kickball	~~IIII~~ II
hopscotch	II

4. Predict. Which game will children most likely choose?

   _____

5. Predict. Which game will children least likely choose?

   _____

© Houghton Mifflin Harcourt Publishing Company

Lesson Check

1. Which insect did the most children choose?

Our Favorite Insect		Total
ladybug	III	3
bee	I	1
butterfly	~~IIII~~ II	7

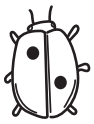
○

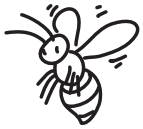
○

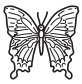
○

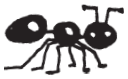
○

Spiral Review

2. Which number is greater than 54? (Lesson 7.1)

45 ○ 50 ○ 54 ○ 57 ○

3.

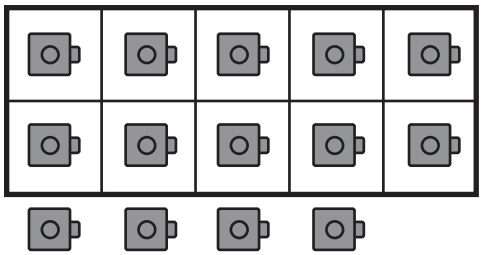

Which shows the same number? (Lesson 6.3)

4 ○ 10 ○ 14 ○ 41 ○

© Houghton Mifflin Harcourt Publishing Company

Name _____

Problem Solving • Represent Data

Bella made a tally chart to show the favorite sport of 10 friends.

Our Favorite Sport	
Soccer	~~IIII~~ I
Basketball	III
Baseball	I

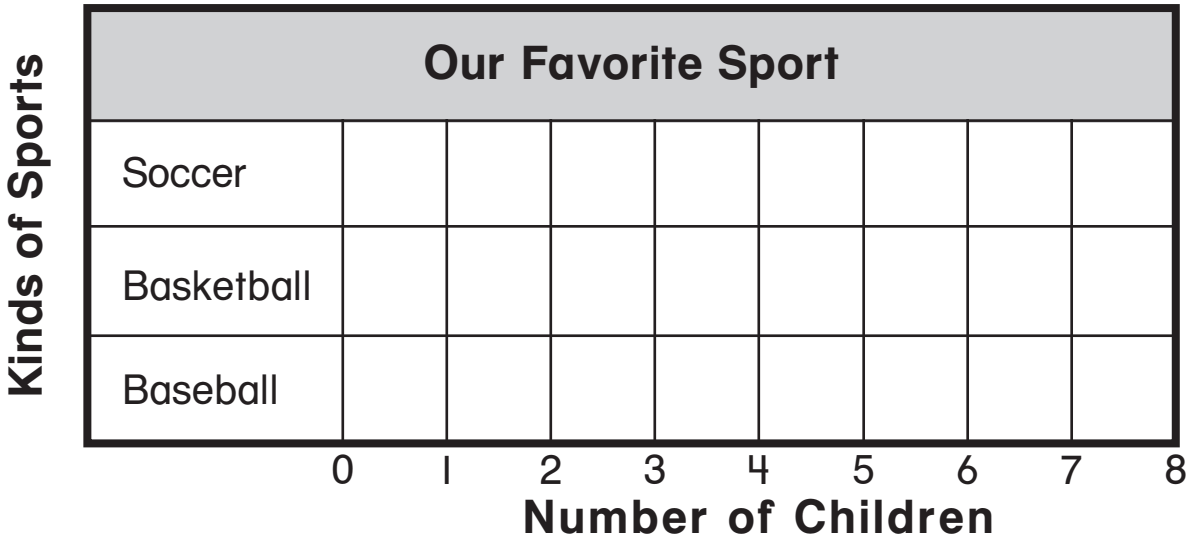

Use the tally chart to make a bar graph.

Use the graph to solve.

1. How many friends chose soccer?

   _____ friends

2. How many friends chose soccer or basketball?

   _____ friends

© Houghton Mifflin Harcourt Publishing Company

Lesson Check

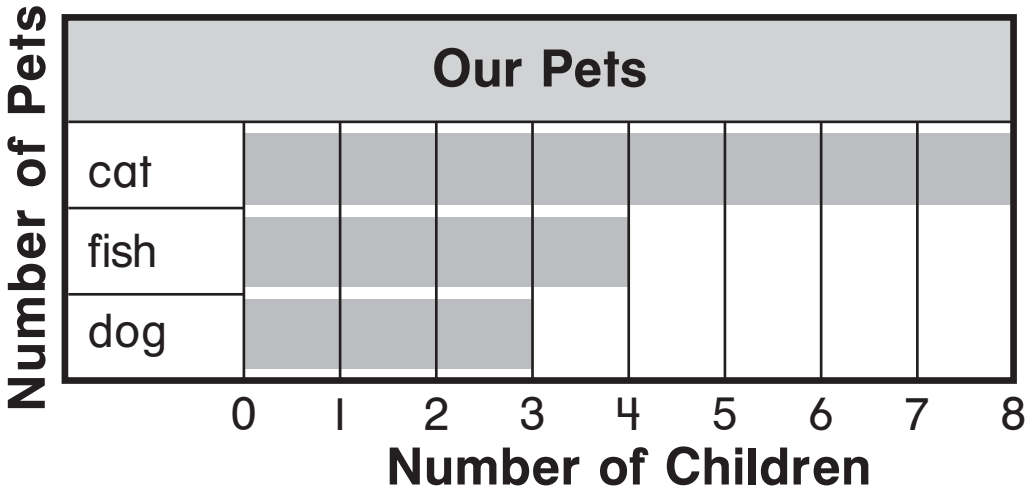

1. Use the graph. How many more children have fish than a dog?

1 more ○ 3 more ○ 4 more ○ 5 more ○

Spiral Review

2. Which ribbon is the shortest? (Lesson 9.1)

○ 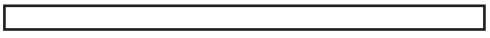

○ 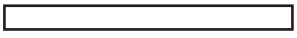

○ 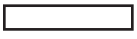

○ 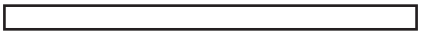

3.

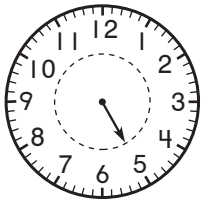

Look at the hour hand. What is the time? (Lesson 9.6)

6 o'clock ○ 5:00 ○ 4:00 ○ 3 o'clock ○

© Houghton Mifflin Harcourt Publishing Company

Name _____

Chapter 10 Extra Practice

Lessons 10.1 – 10.2 (pp. 413–420)

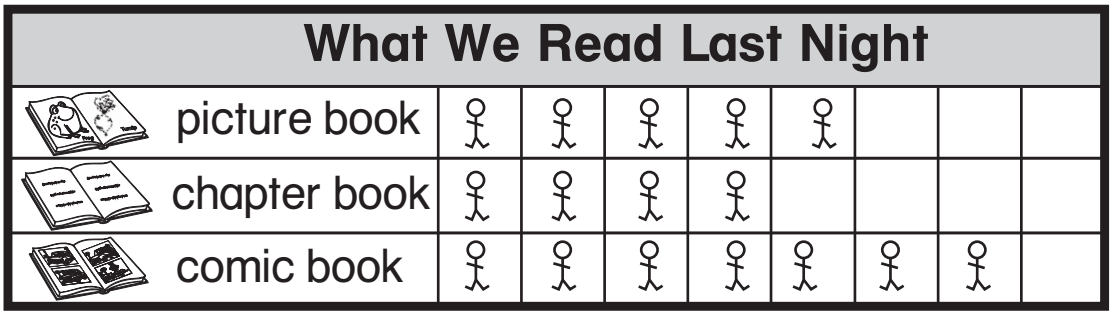

Use the picture graph to answer the question.

Each 🧍 stands for 1 child.

1. How many children read 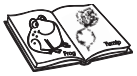 last night? _____ children

2. Which book did the most children read? Circle. 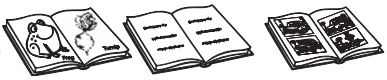

Lesson 10.3 (pp. 421–424)

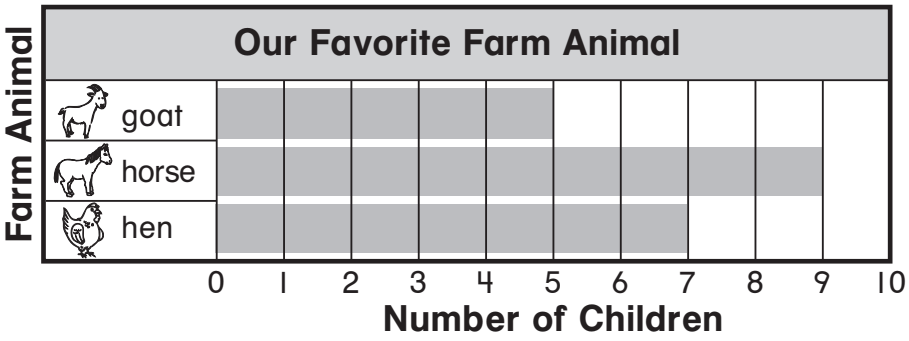

Use the bar graph to answer the question.

1. How many children chose 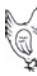 ?

   _____ children

2. How many more children chose 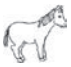 than 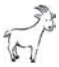 ?

   _____ more children

© Houghton Mifflin Harcourt Publishing Company

Lesson 10.4 (pp. 425–427)

Ask 10 friends which toy they like best.

1. Make a bar graph.

Our Favorite Toy											
Toy											
toy rabbit											
puzzle											
baseball											
	0	1	2	3	4	5	6	7	8	9	10

Number of Children

2.

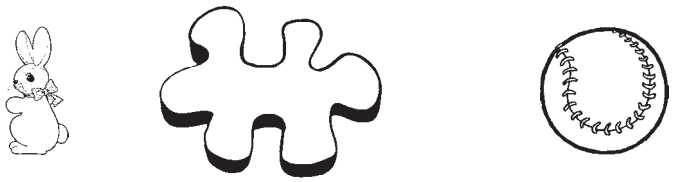

Which toy did the most children choose? Circle.

3. How many children chose ? _____ children

Lessons 10.5 – 10.6 (pp. 429–436)

Complete the tally chart.

Our Favorite Class Pet		Total
guinea pig	~~IIII~~ IIII	
fish	IIII	

Use the tally chart to answer each question.

1.

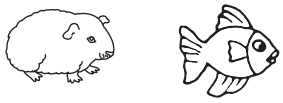

Which pet did more children choose? Circle.

_____

2. How many more children chose
than ? _____ more children

© Houghton Mifflin Harcourt Publishing Company